Tạo đồng hồ

Họ và Tên:

Vẽ kim giờ và kim phút trên đồng hồ để nó đại diện cho thời gian được hiển thị.

1)

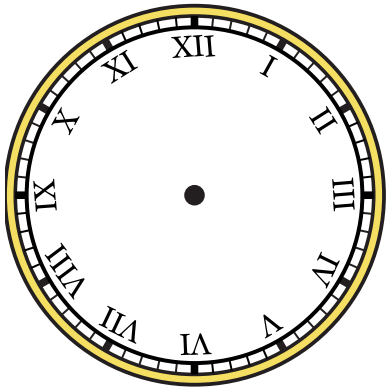

11:05

2)

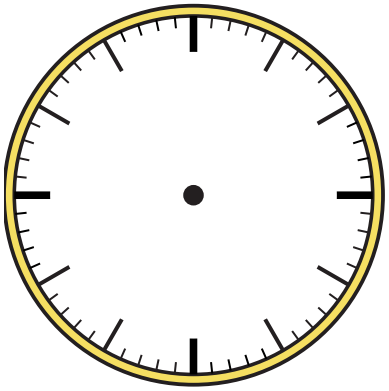

12:00

3) 1:05

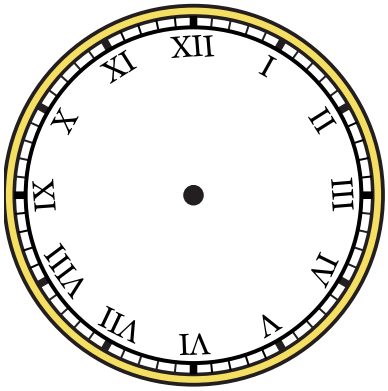

4) 4:30

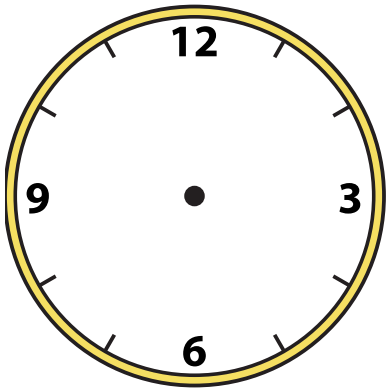

5) 3:30

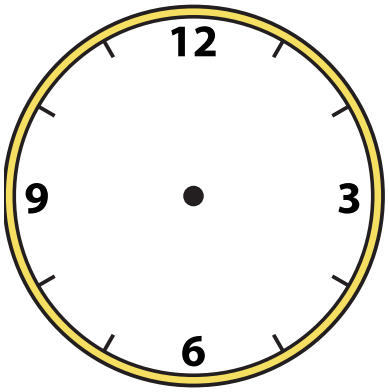

6) 5:55

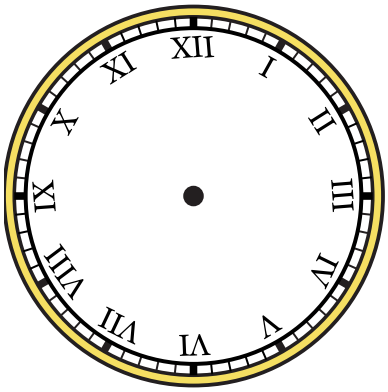

7)

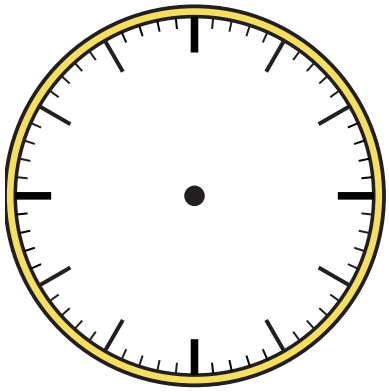

12:10

8) 2:20

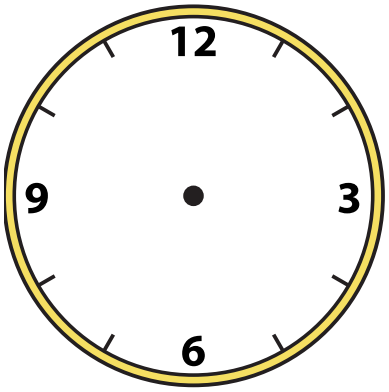

9) 1:20

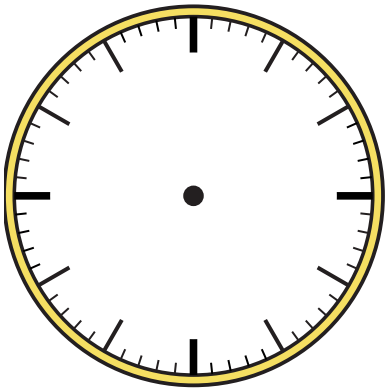

Tạo đồng hồ

Họ và Tên: **Lời giải**

Vẽ kim giờ và kim phút trên đồng hồ để nó đại diện cho thời gian được hiển thị.

1)

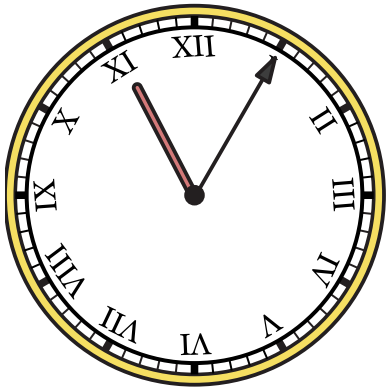

11:05

2)

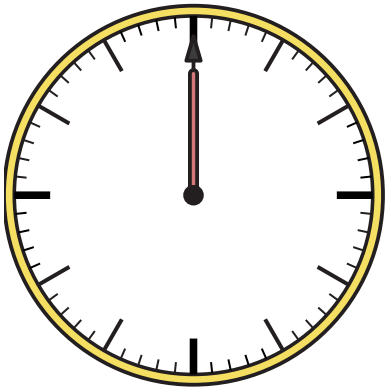

12:00

3) 1:05

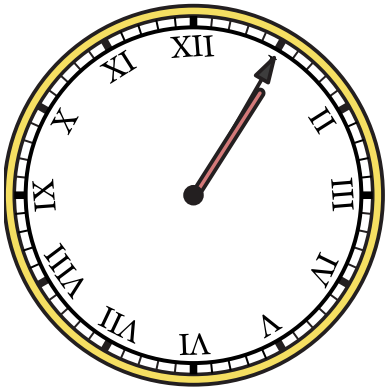

4) 4:30

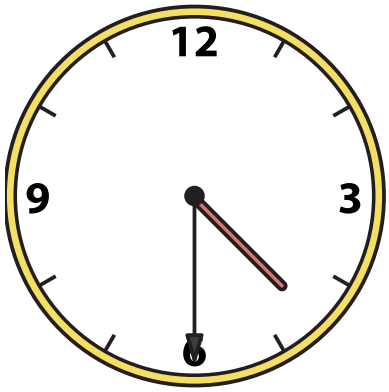

5) 3:30

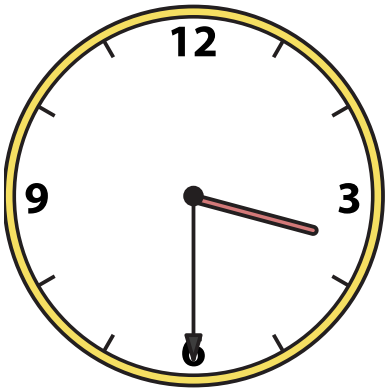

6) 5:55

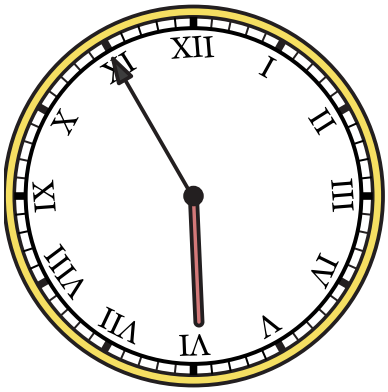

7)

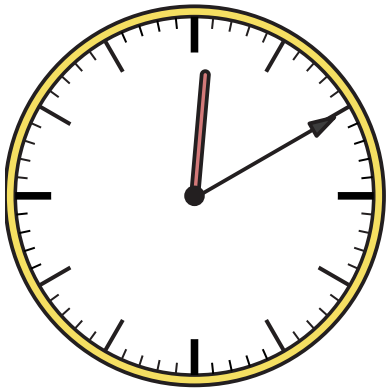

12:10

8) 2:20

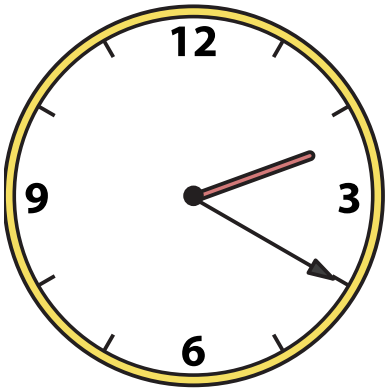

9) 1:20

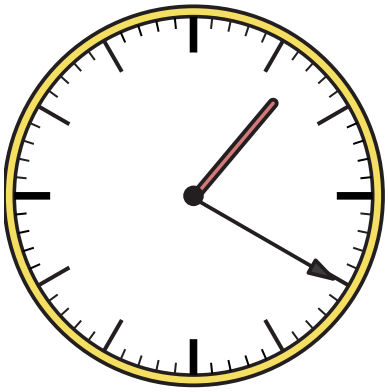