Vẽ kim giờ và kim phút trên đồng hồ để nó đại diện cho thời gian được hiển thị.

1) 3:00

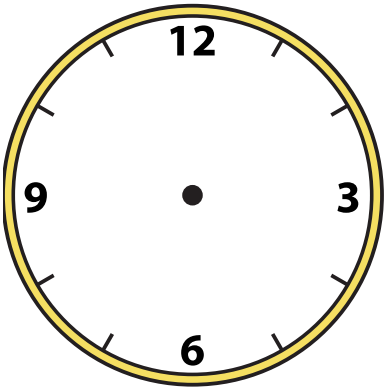

2)

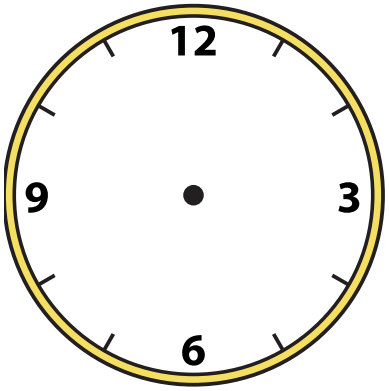

10:20

3) 5:55

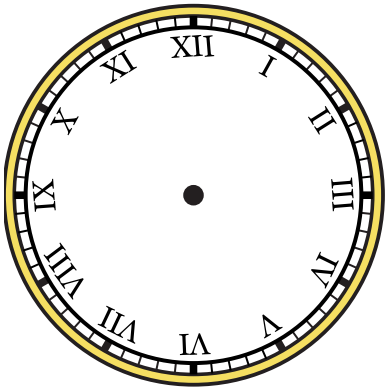

4) 7:50

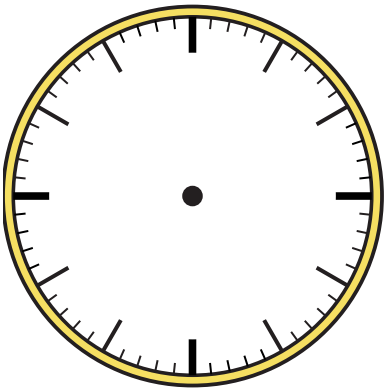

5)

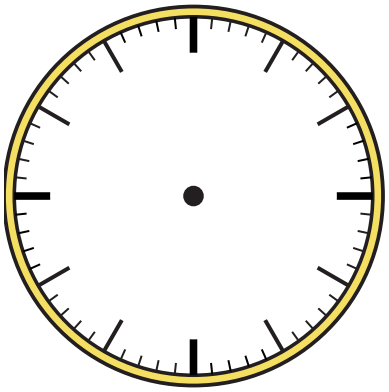

10:10

6) 2:25

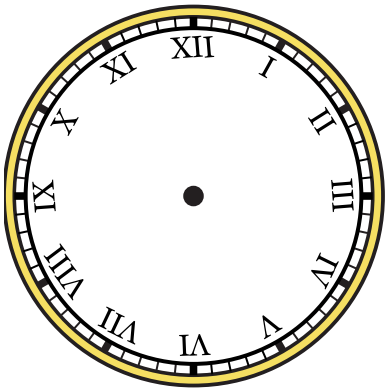

7) 7:00

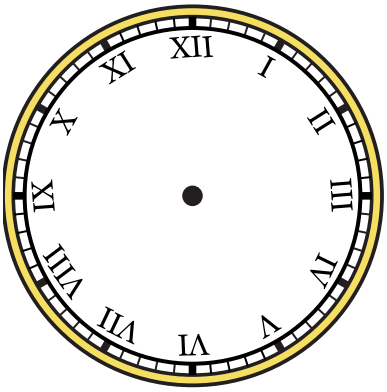

8) 9:25

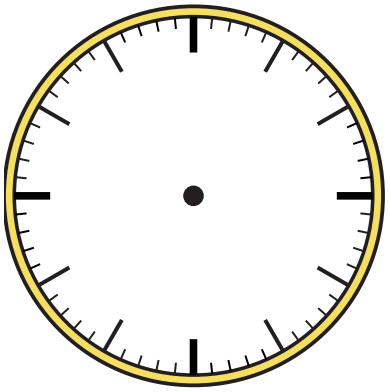

9) 1:10

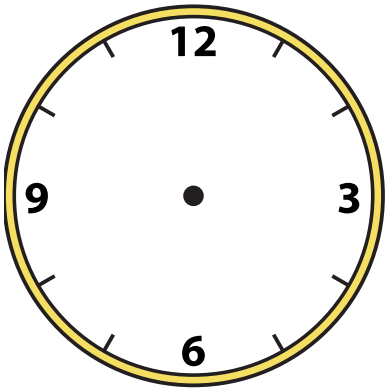

1-9	89	78	67	56	44	33	22	11	0

Vẽ kim giờ và kim phút trên đồng hồ để nó đại diện cho thời gian được hiển thị.

1) 3:00

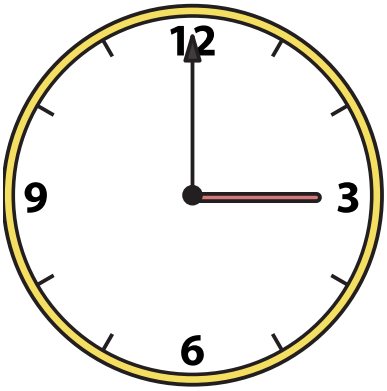

2)

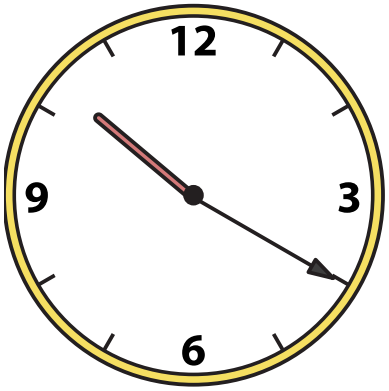

10:20

3) 5:55

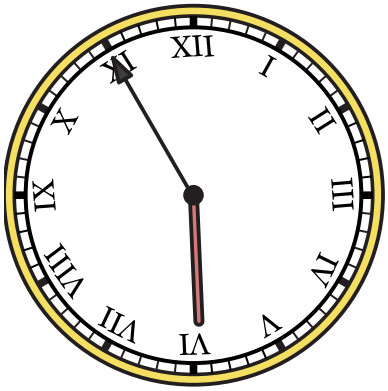

4) 7:50

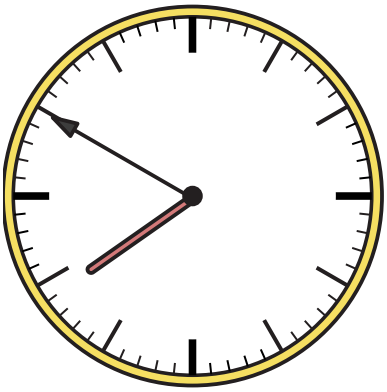

5)

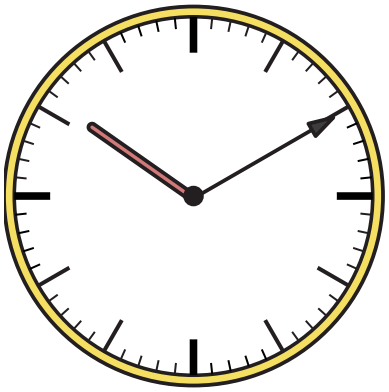

10:10

6) 2:25

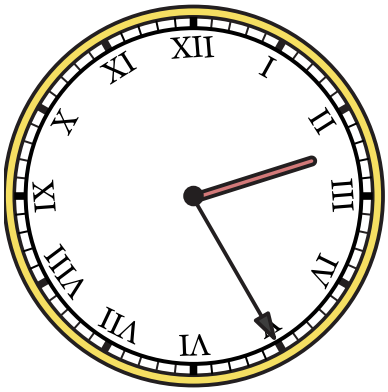

7) 7:00

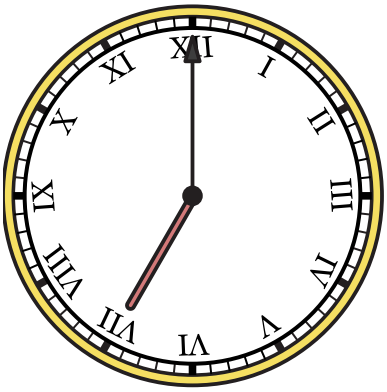

8) 9:25

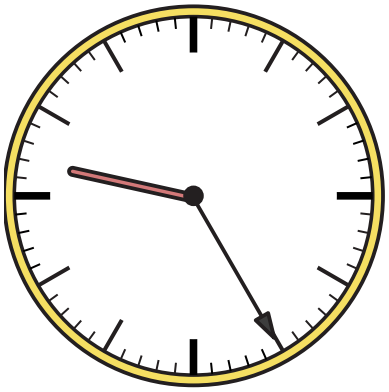

9) 1:10

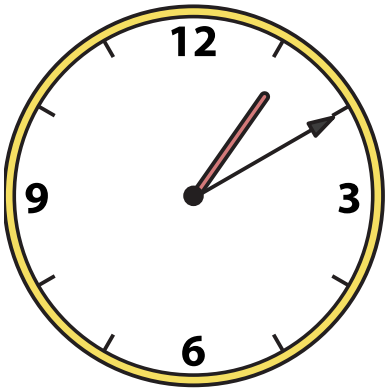

1-9	89	78	67	56	44	33	22	11	0