Tạo đồng hồ

Họ và Tên:

Vẽ kim giờ và kim phút trên đồng hồ để nó đại diện cho thời gian được hiển thị.

1) 6:57

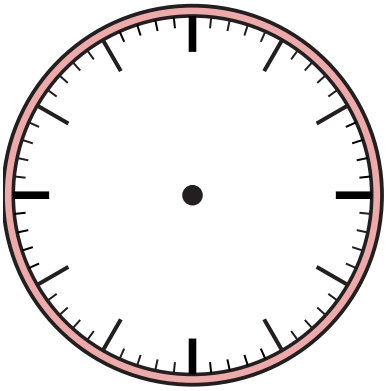

2)

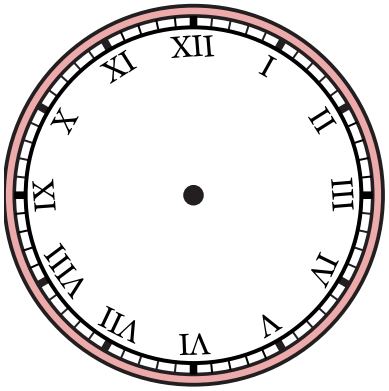

11:57

3)

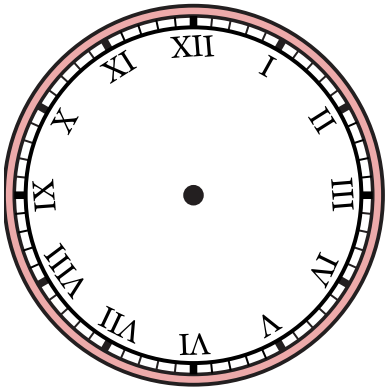

12:26

4) 7:21

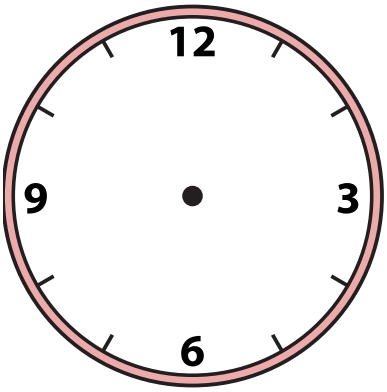

5)

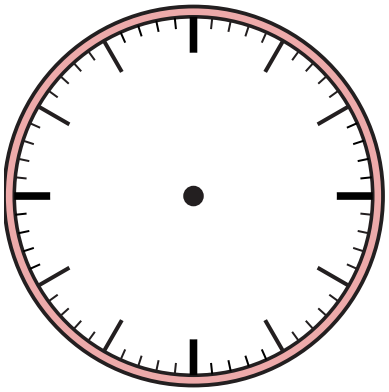

12:08

6)

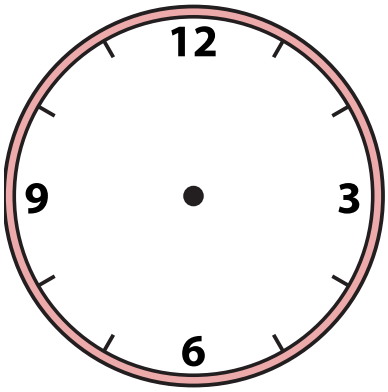

12:09

7) 8:57

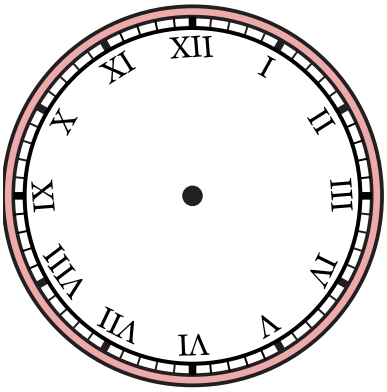

8)

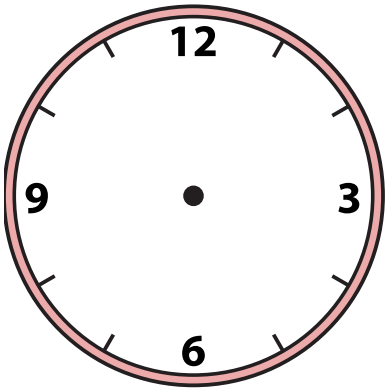

11:03

9)

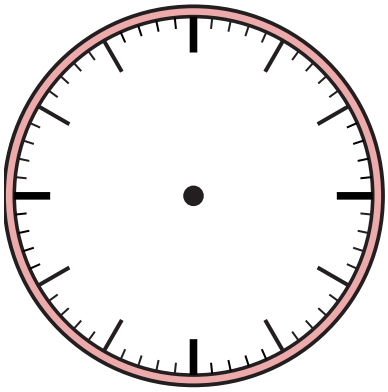

11:07

Tạo đồng hồ

Họ và Tên: **Lời giải**

Vẽ kim giờ và kim phút trên đồng hồ để nó đại diện cho thời gian được hiển thị.

1) 6:57

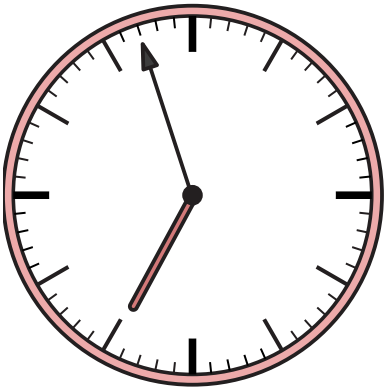

2)

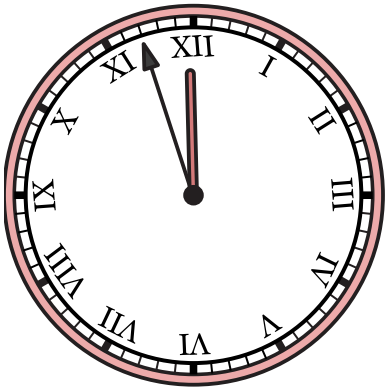

11:57

3)

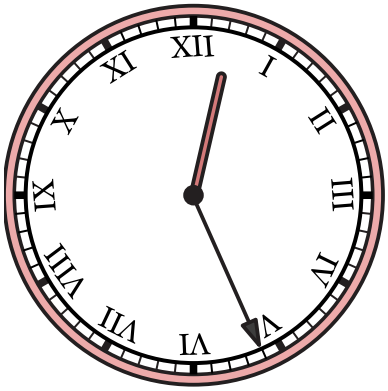

12:26

4) 7:21

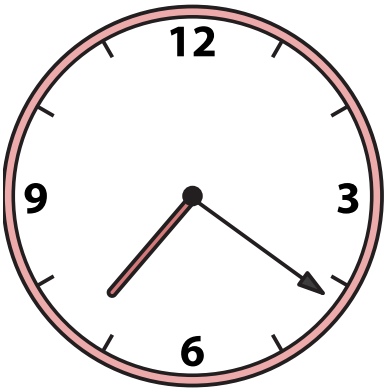

5)

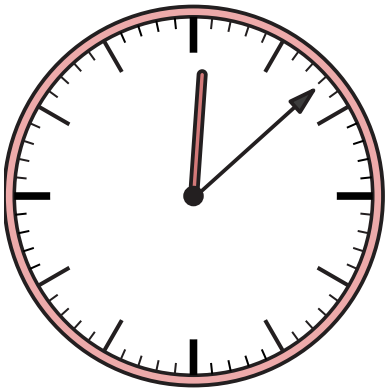

12:08

6)

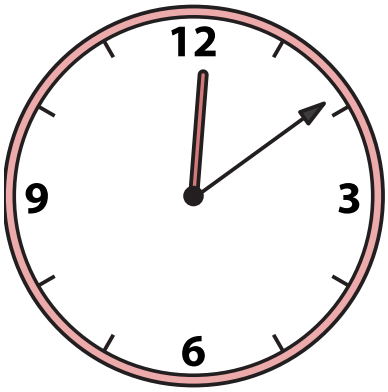

12:09

7) 8:57

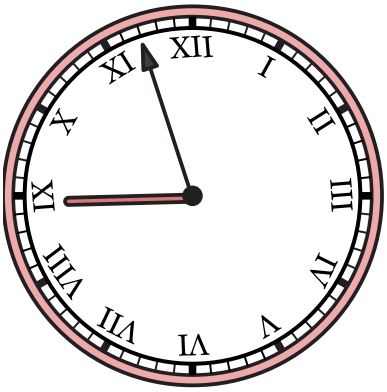

8)

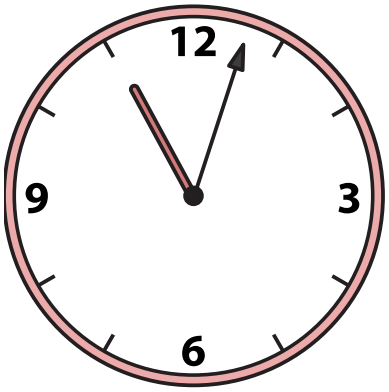

11:03

9)

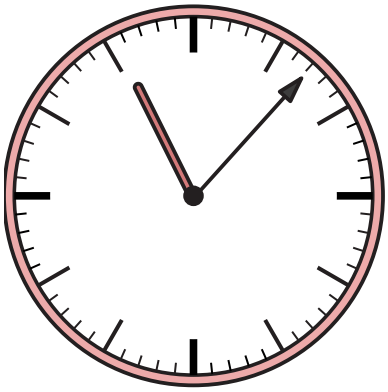

11:07

1-9	89	78	67	56	44	33	22	11	0