Vẽ kim giờ và kim phút trên đồng hồ để nó đại diện cho thời gian được hiển thị.

1) 3:04

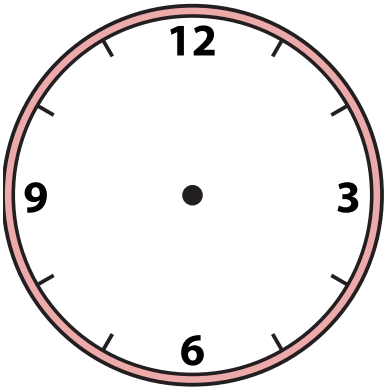

2)

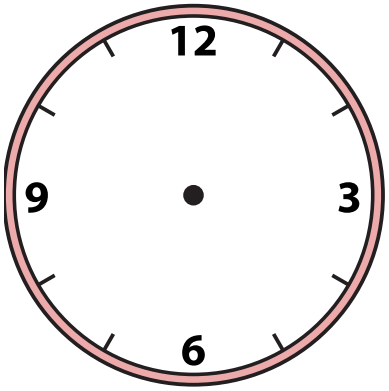

10:24

3) 5:57

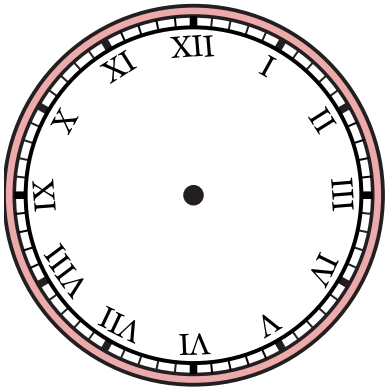

4) 7:54

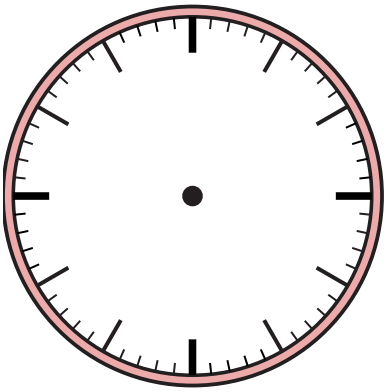

5)

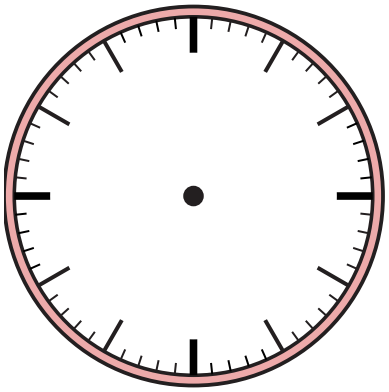

10:12

6) 2:29

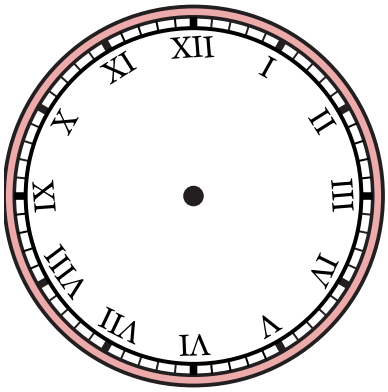

7) 7:00

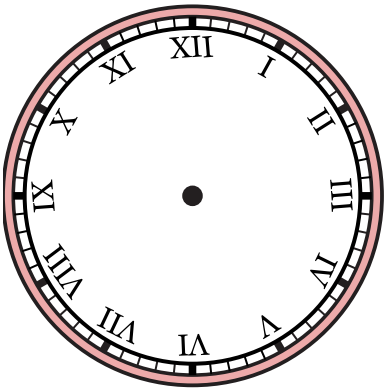

8) 9:28

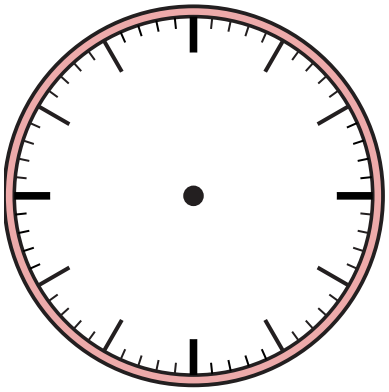

9) 1:13

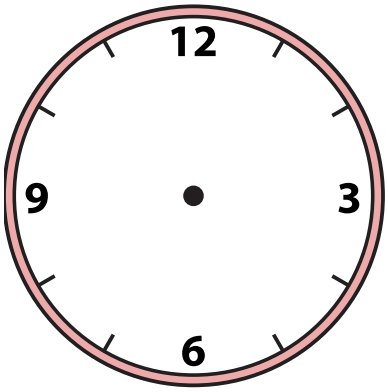

1-9	89	78	67	56	44	33	22	11	0

Vẽ kim giờ và kim phút trên đồng hồ để nó đại diện cho thời gian được hiển thị.

1) 3:04

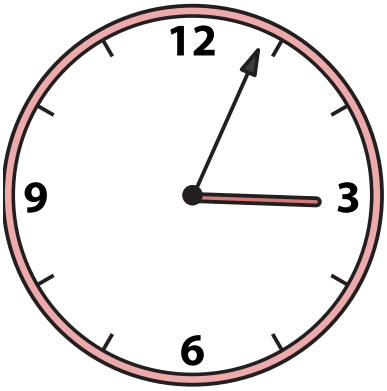

2)

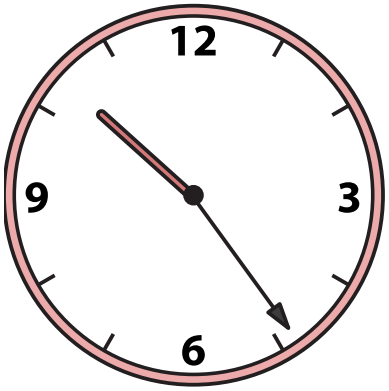

10:24

3) 5:57

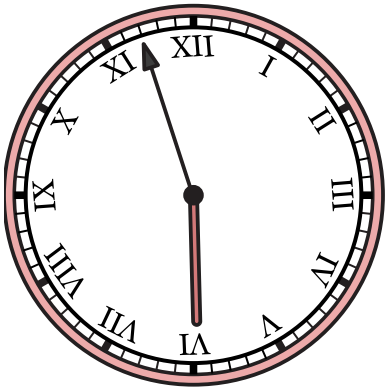

4) 7:54

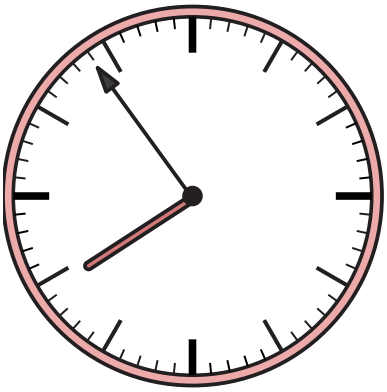

5)

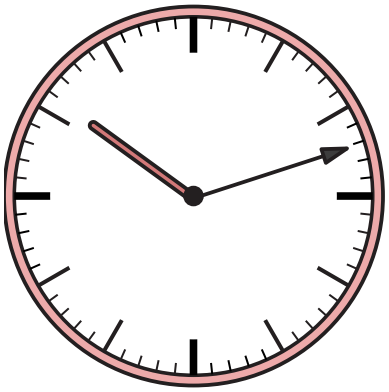

10:12

6) 2:29

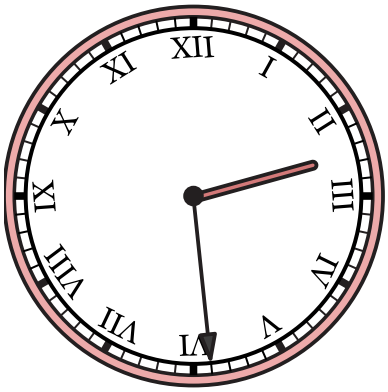

7) 7:00

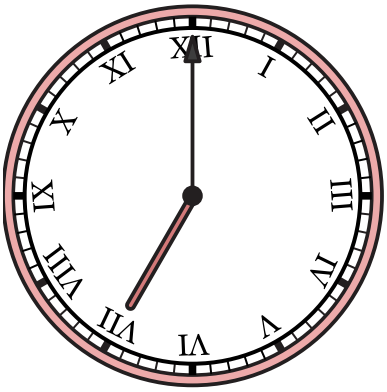

8) 9:28

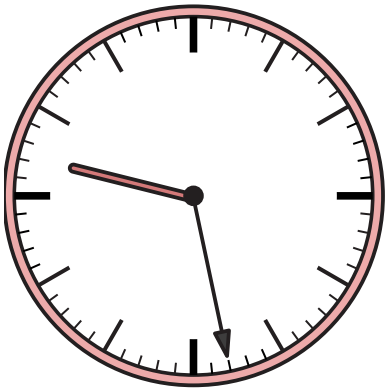

9) 1:13

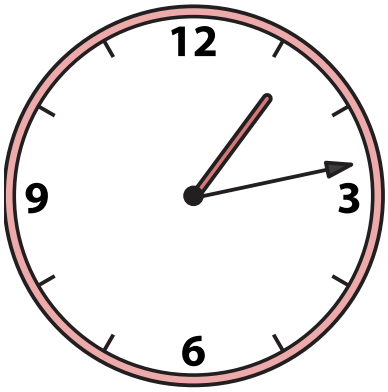

1-9	89	78	67	56	44	33	22	11	0