Vẽ kim giờ và kim phút trên đồng hồ để nó đại diện cho thời gian được hiển thị.

1) 2:56

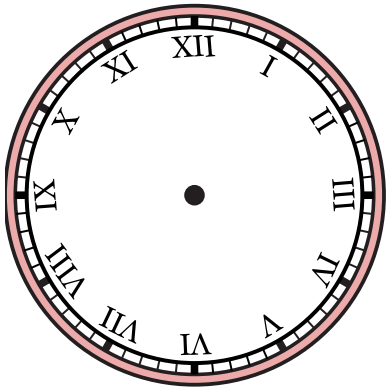

2) 2:20

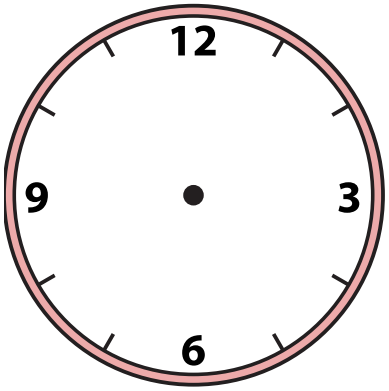

3) 8:01

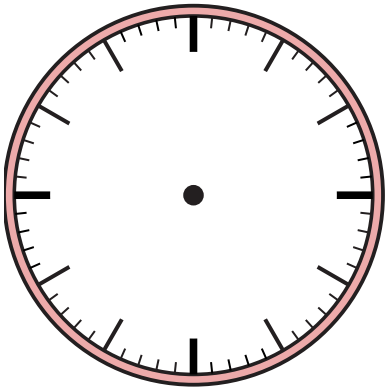

4) 4:27

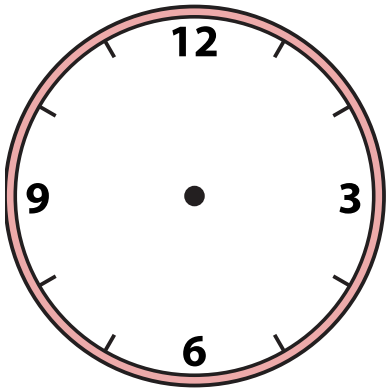

5)

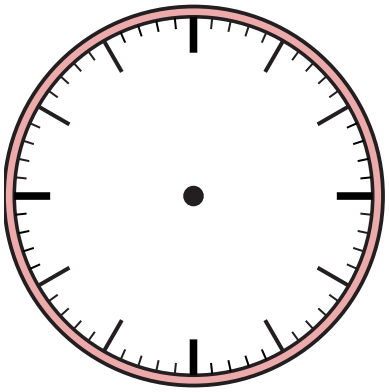

10:52

6)

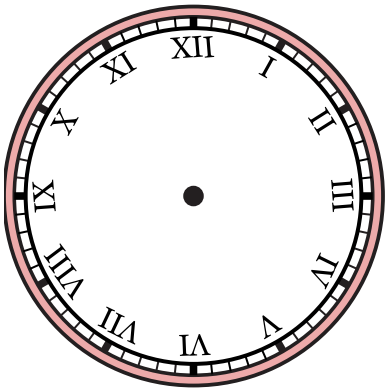

11:24

7) 4:22

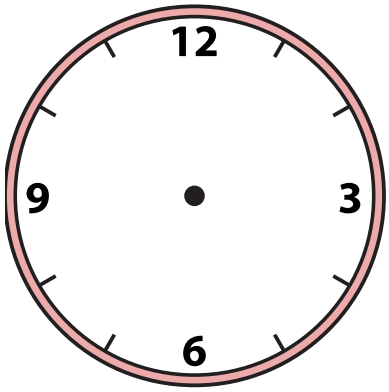

8) 5:44

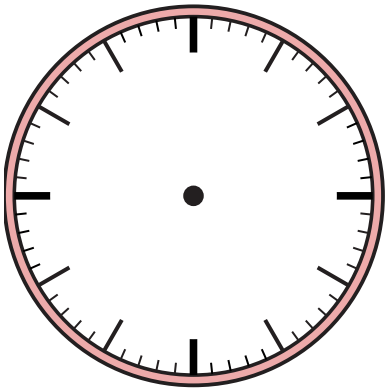

9)

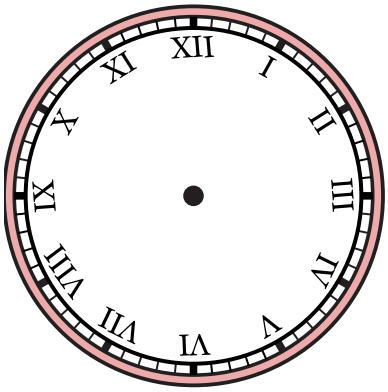

12:25

1-9	89	78	67	56	44	33	22	11	0

Vẽ kim giờ và kim phút trên đồng hồ để nó đại diện cho thời gian được hiển thị.

1) 2:56

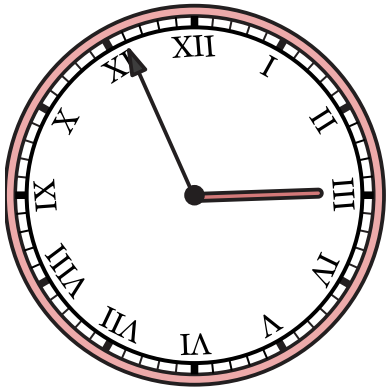

2) 2:20

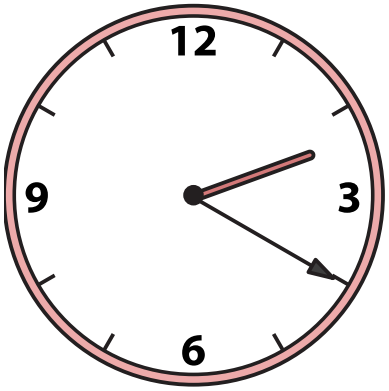

3) 8:01

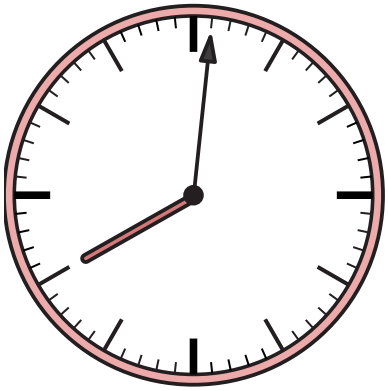

4) 4:27

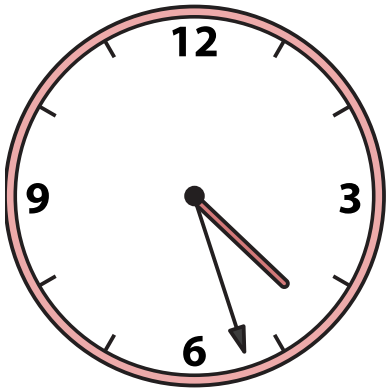

5)

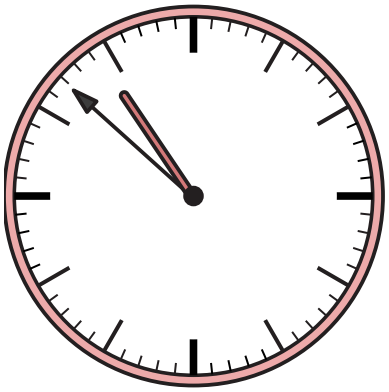

10:52

6)

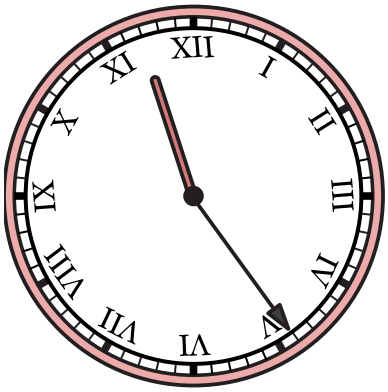

11:24

7) 4:22

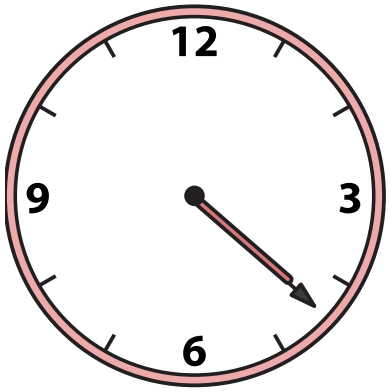

8) 5:44

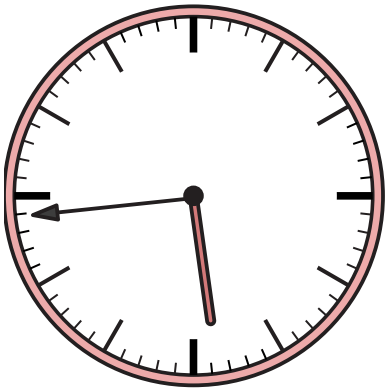

9)

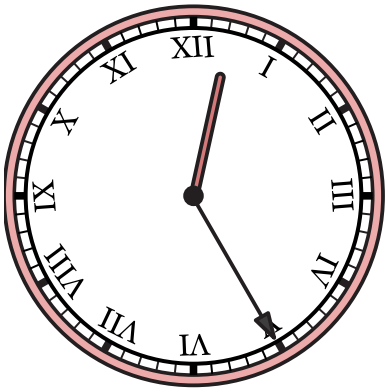

12:25

1-9	89	78	67	56	44	33	22	11	0