**Vẽ kim giờ và kim phút trên đồng hồ để nó đại diện cho thời gian được hiển thị.**

**1)** 3:30

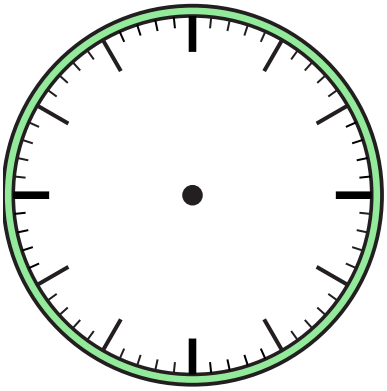

**2)** 3:00

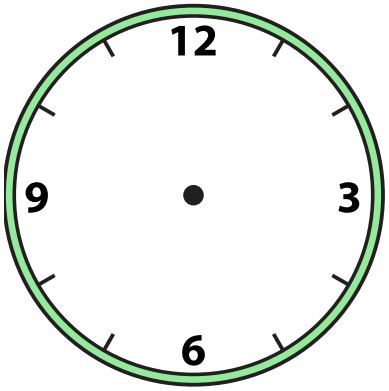


**3)** 4:30

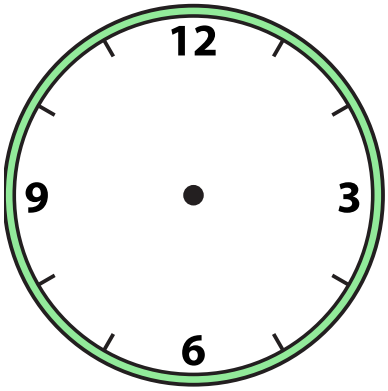


**4)** 8:30

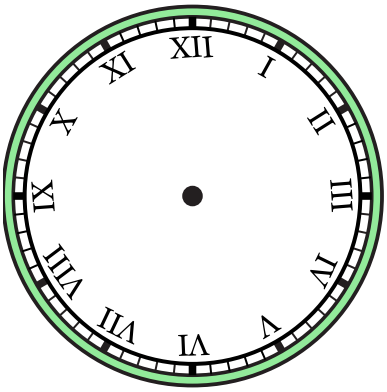


**5)** 1:30

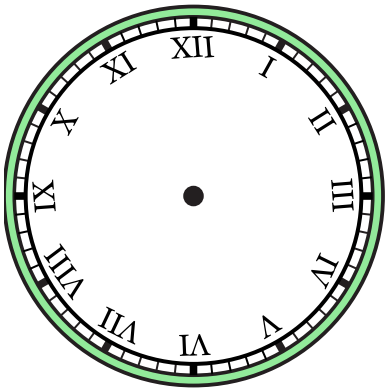


**6)** 9:00

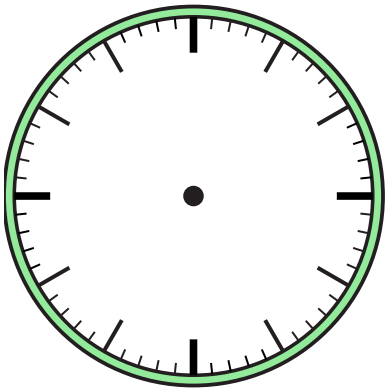

**7)** 7:00

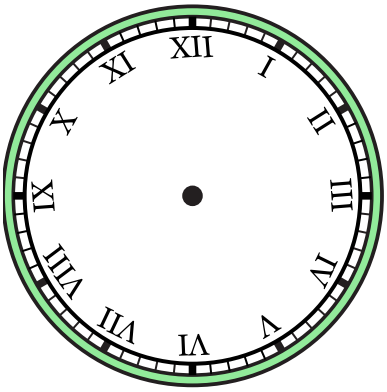


**8)** 6:00

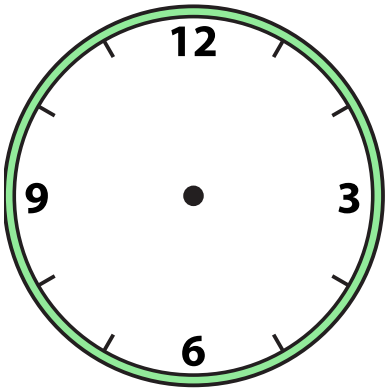


**9)** 5:00

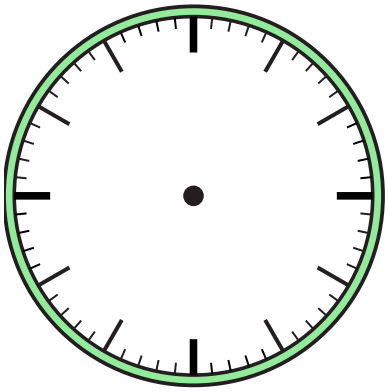



| 1-9 | 89 | 78 | 67 | 56 | 44 | 33 | 22 | 11 | 0 |
|---|---|---|---|---|---|---|---|---|---|

**Vẽ kim giờ và kim phút trên đồng hồ để nó đại diện cho thời gian được hiển thị.**

**1)** 3:30

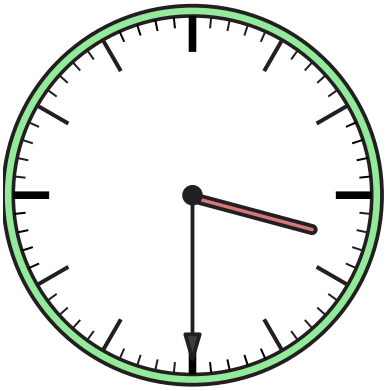

**2)** 3:00

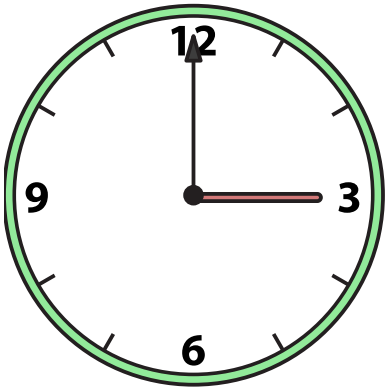


**3)** 4:30

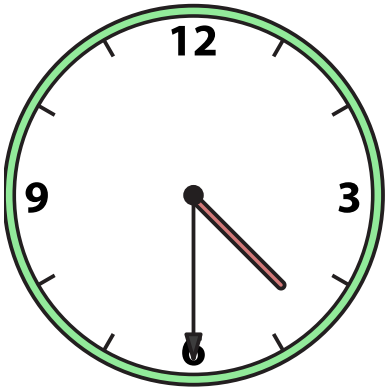


**4)** 8:30

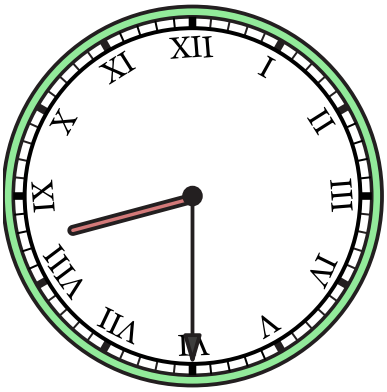


**5)** 1:30

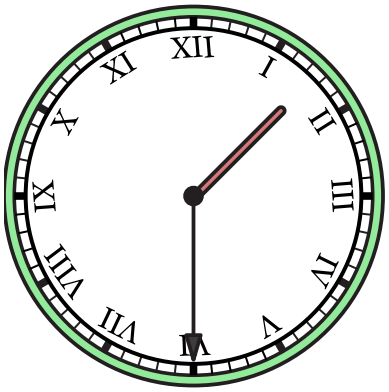


**6)** 9:00

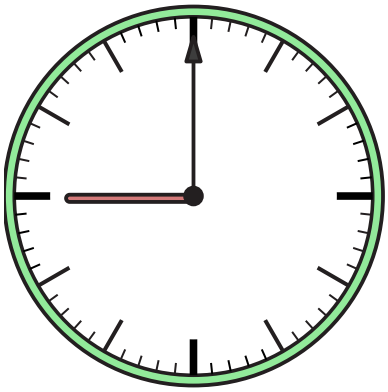

**7)** 7:00

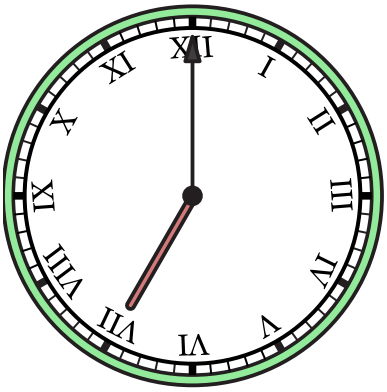


**8)** 6:00

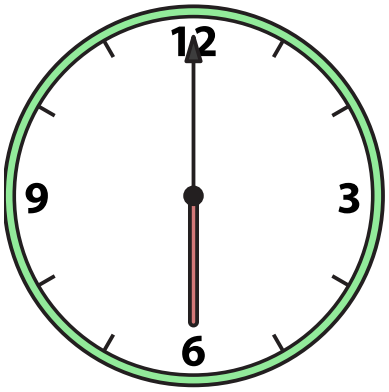


**9)** 5:00

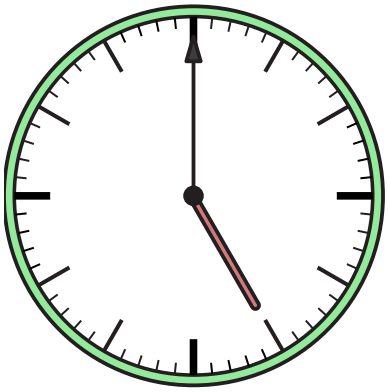



| 1-9 | 89 | 78 | 67 | 56 | 44 | 33 | 22 | 11 | 0 |
|---|---|---|---|---|---|---|---|---|---|