Tạo đồng hồ

Họ và Tên:

Vẽ kim giờ và kim phút trên đồng hồ để nó đại diện cho thời gian được hiển thị.

1) 3:30

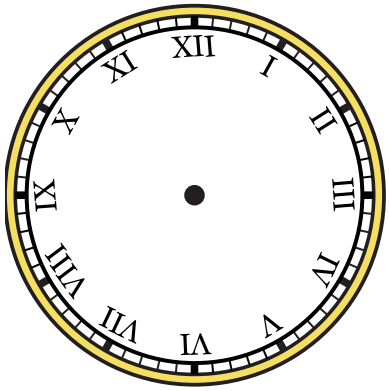

2)

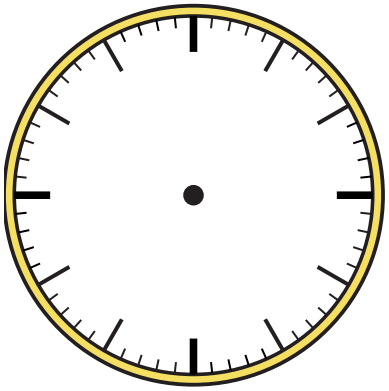

10:00

3) 8:15

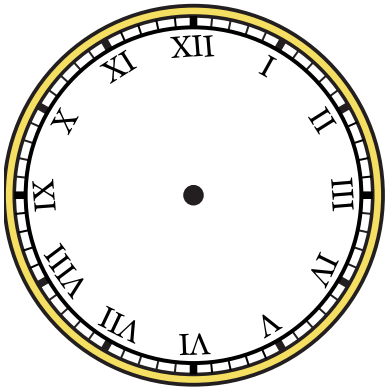

4) 4:15

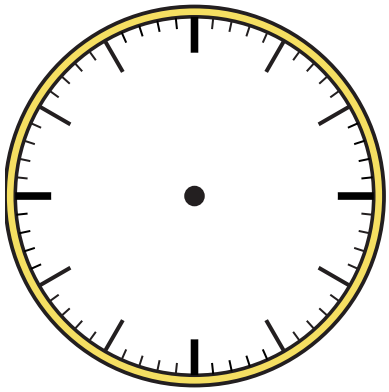

5) 2:45

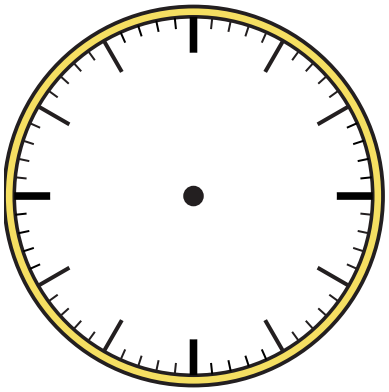

6) 4:30

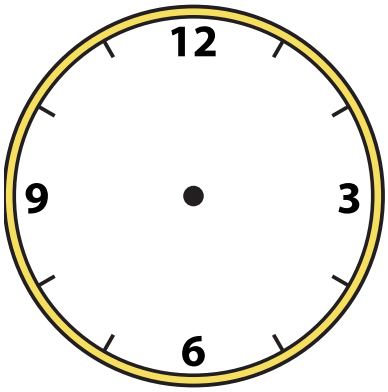

7) 1:15

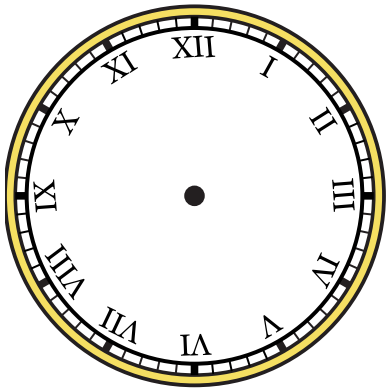

8) 9:45

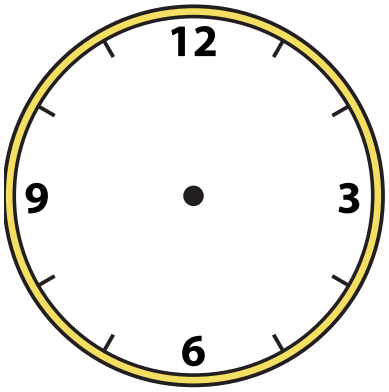

9)

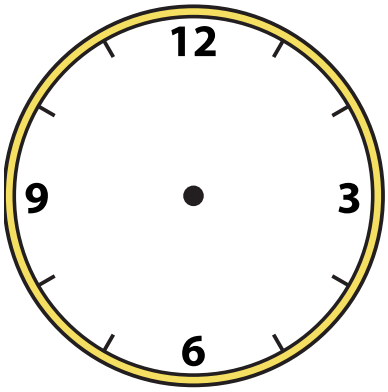

12:00

Tạo đồng hồ

Họ và Tên: **Lời giải**

Vẽ kim giờ và kim phút trên đồng hồ để nó đại diện cho thời gian được hiển thị.

1) 3:30

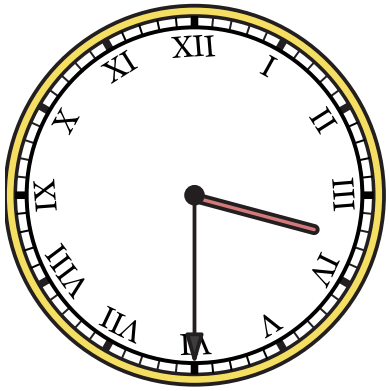

2)

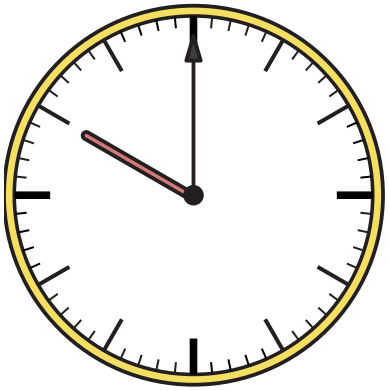

10:00

3) 8:15

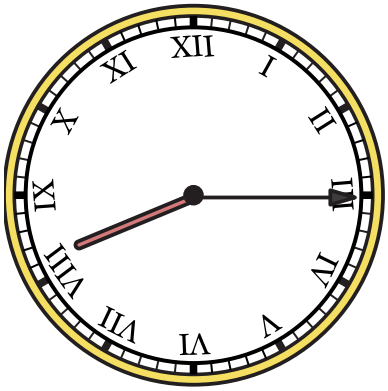

4) 4:15

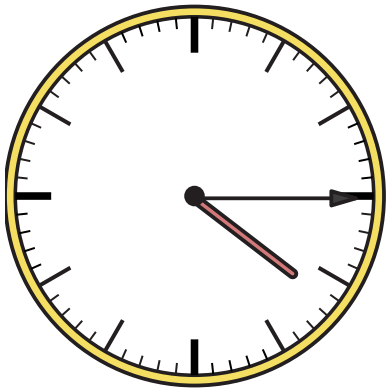

5) 2:45

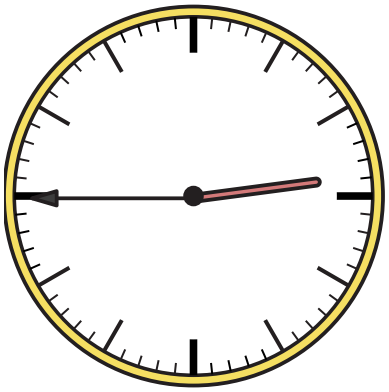

6) 4:30

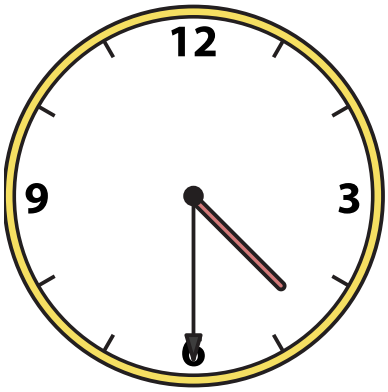

7) 1:15

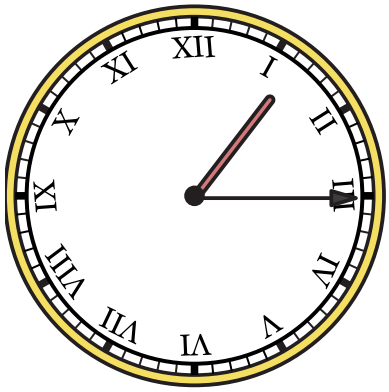

8) 9:45

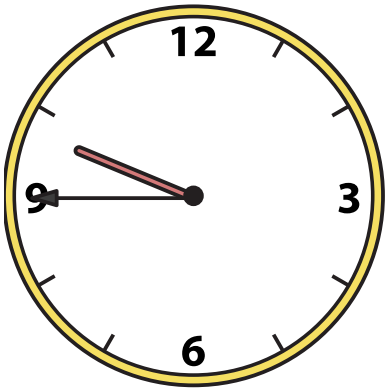

9)

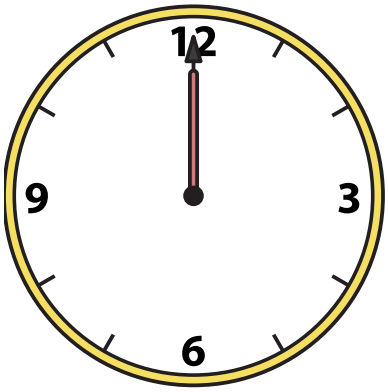

12:00