Vẽ kim giờ và kim phút trên đồng hồ để nó đại diện cho thời gian được hiển thị.

1)

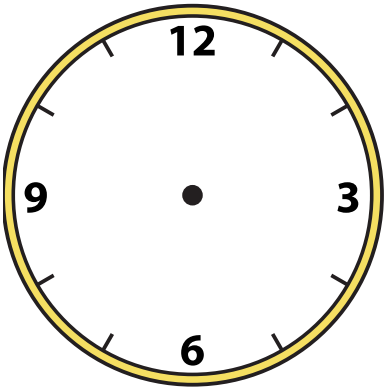

12:00

2) 6:15

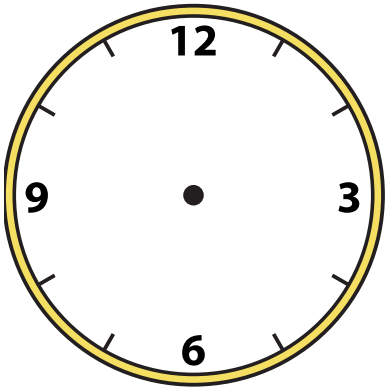

3) 7:45

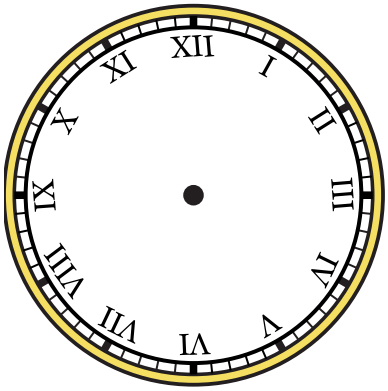

4) 8:30

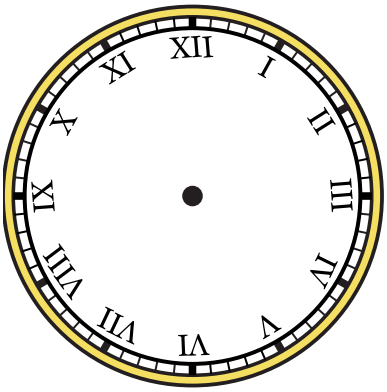

5) 2:00

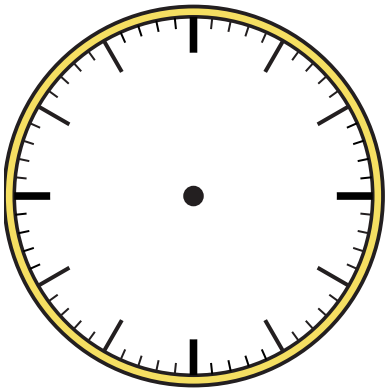

6) 2:45

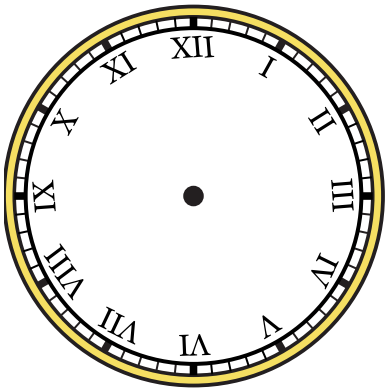

7)

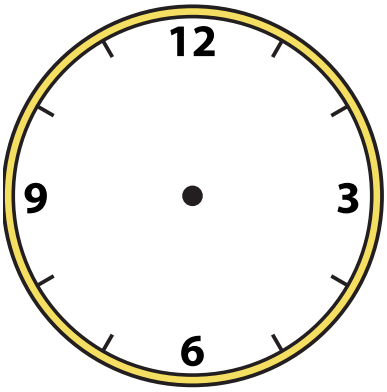

12:15

8) 2:30

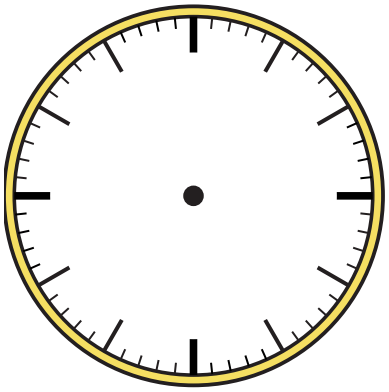

9) 9:45

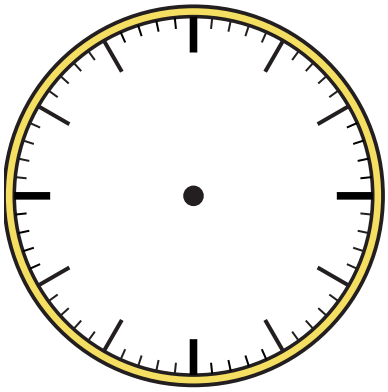

1-9	89	78	67	56	44	33	22	11	0

Tạo đồng hồ

Họ và Tên: **Lời giải**

Vẽ kim giờ và kim phút trên đồng hồ để nó đại diện cho thời gian được hiển thị.

1)

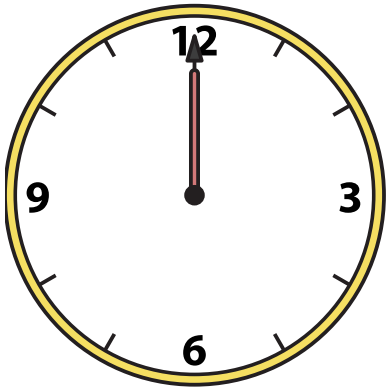

12:00

2) 6:15

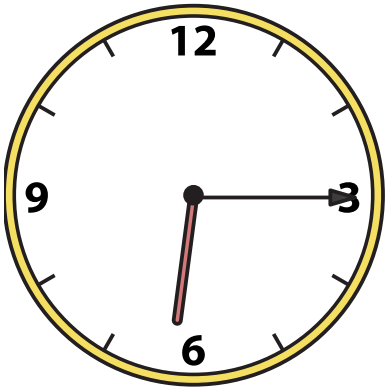

3) 7:45

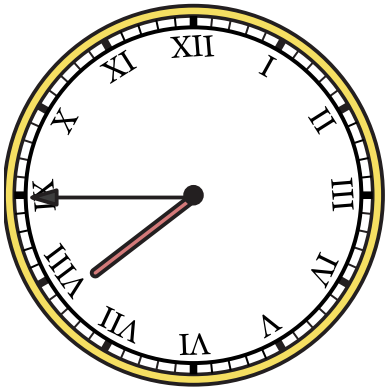

4) 8:30

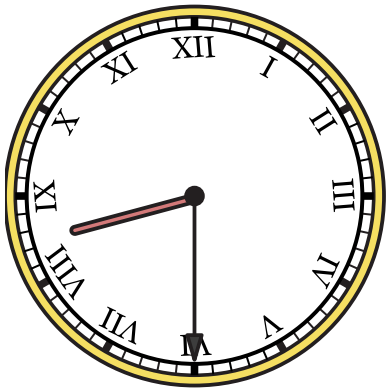

5) 2:00

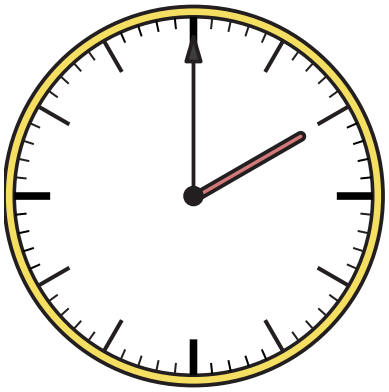

6) 2:45

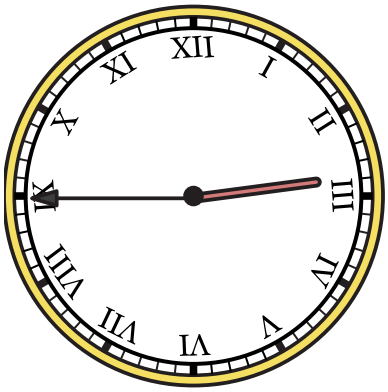

7)

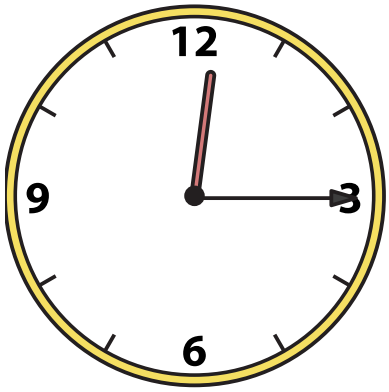

12:15

8) 2:30

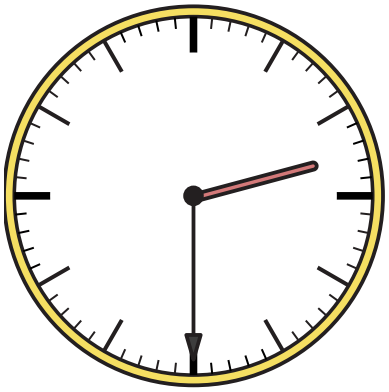

9) 9:45

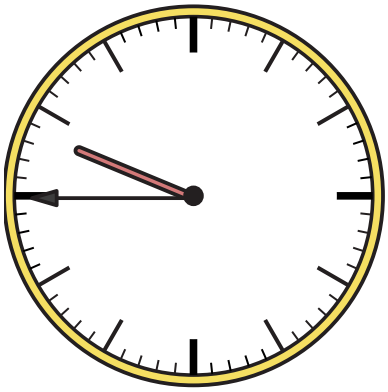

1-9	89	78	67	56	44	33	22	11	0