Vẽ kim giờ và kim phút trên đồng hồ để nó đại diện cho thời gian được hiển thị.

1) 1:30

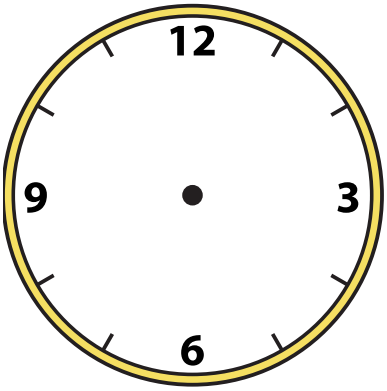

2) 8:00

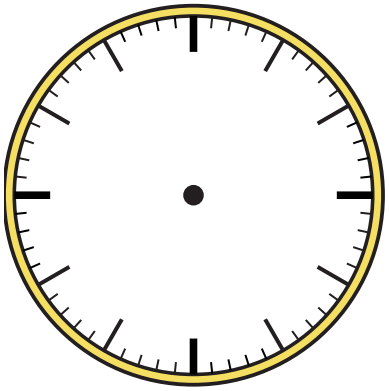

3) 1:45

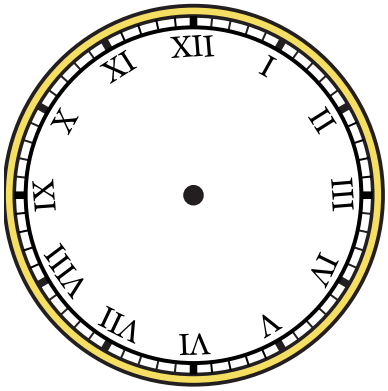

4)

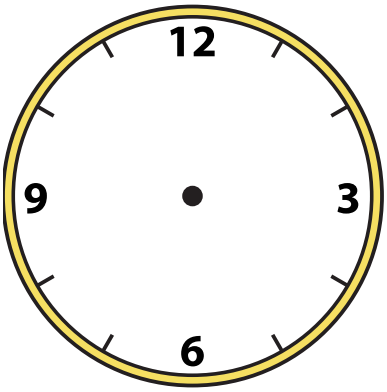

12:30

5) 4:45

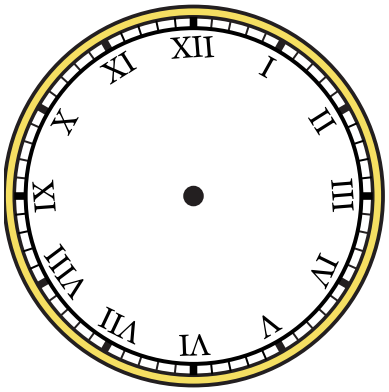

6)

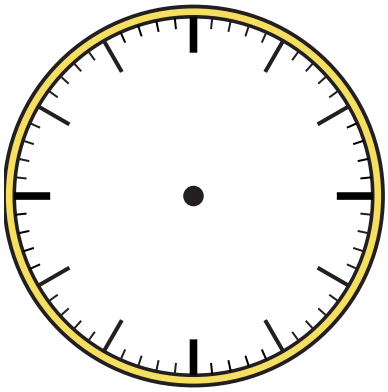

10:30

7) 6:00

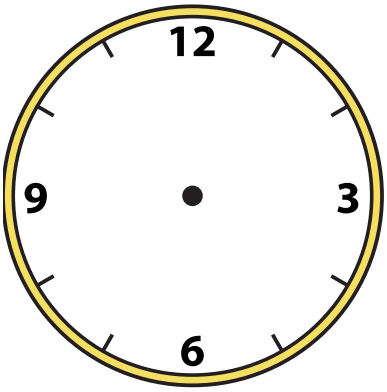

8) 2:15

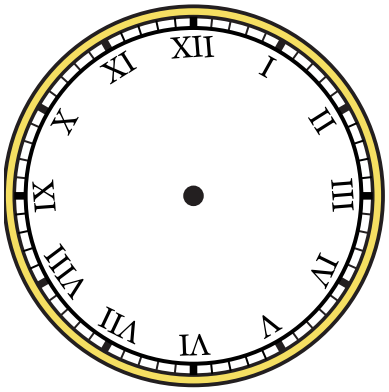

9) 4:00

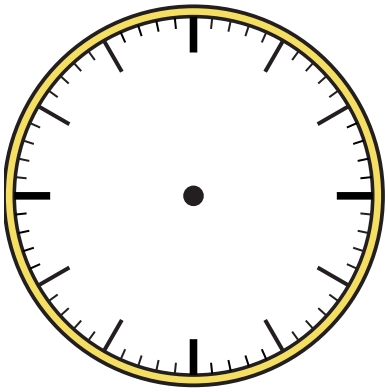

1-9	89	78	67	56	44	33	22	11	0

Vẽ kim giờ và kim phút trên đồng hồ để nó đại diện cho thời gian được hiển thị.

1) 1:30

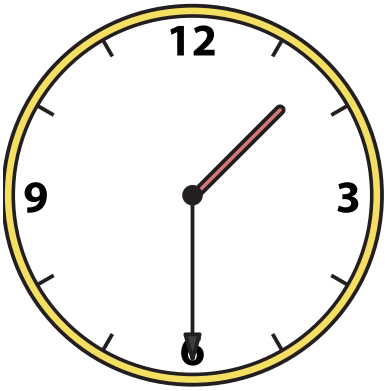

2) 8:00

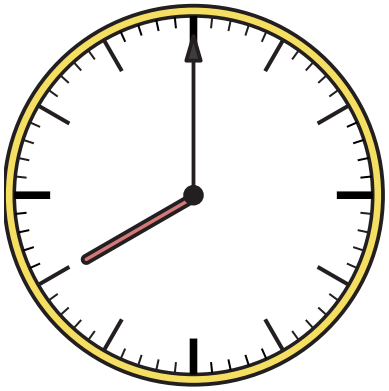

3) 1:45

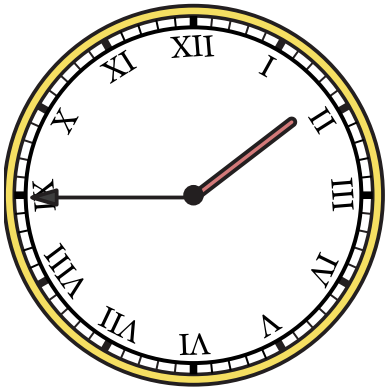

4)

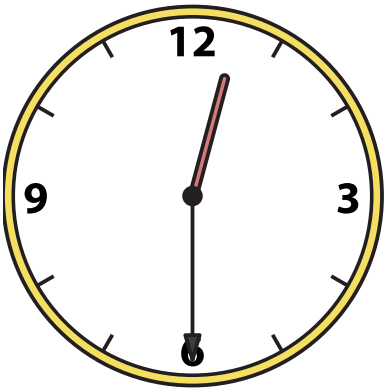

12:30

5) 4:45

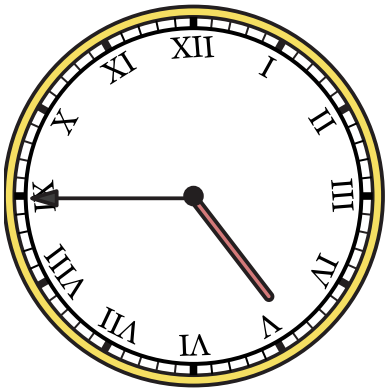

6)

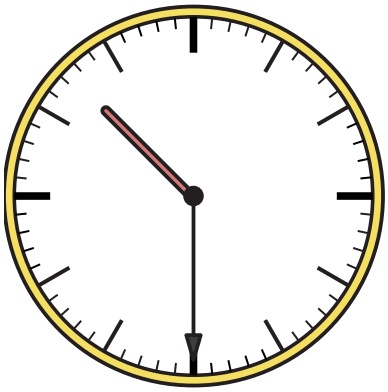

10:30

7) 6:00

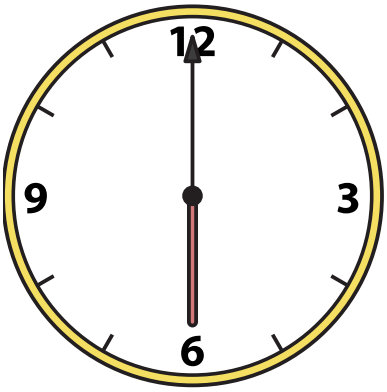

8) 2:15

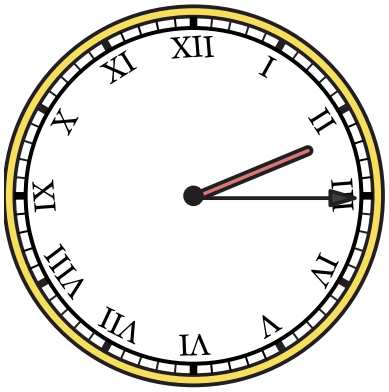

9) 4:00

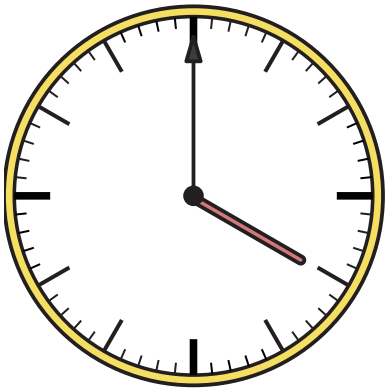

1-9	89	78	67	56	44	33	22	11	0